THE VILLAGE INTERNATIONAL SCHOOL "We Nurture Dreams"

AIM HIGH, TOGETHER WE FLY

Question bank

Grade 1- Maths

Chapter 1- Pre-number Concepts

Questions

1) Which vegetable is bigger? Pumpkin or apple?

2)

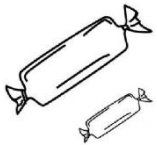

Circle the smallest candy.

3)

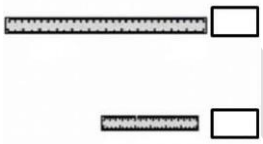

Write L for long and S for short.

4)

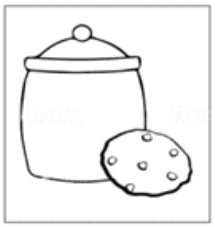

Where is the cookie? Inside or outside?.....

5)

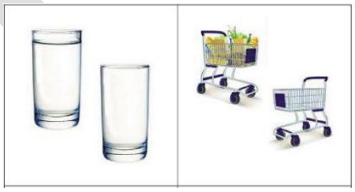

Look at each of the pictures below and circle the item that is full and cross the item that is empty.

6)

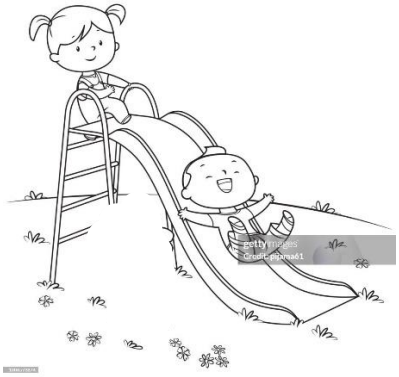

The girl is at the ……. of the slide. (top/bottom)

7)

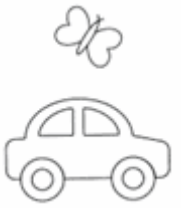

The butterfly is at the ……of the car. (top/bottom)

8)

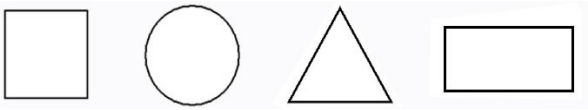

What shape is before the circle? ……(Square/ Triangle)

9)

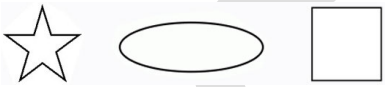

What shape is after the oval? ……(Rectangle/ Star)

10)

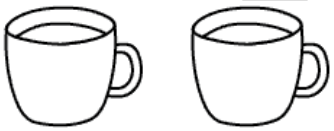

Are these two cups same or different?----------

11)

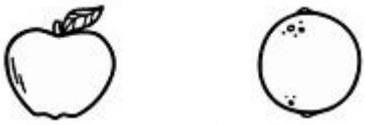

The apple is on the …… [left/right].

12)

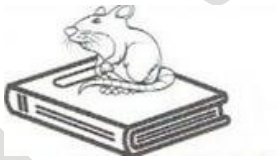

Complete the sentence. The rat is …… the book.

13)

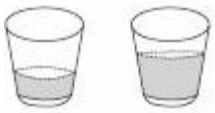

Circle the one with more liquid.

14)

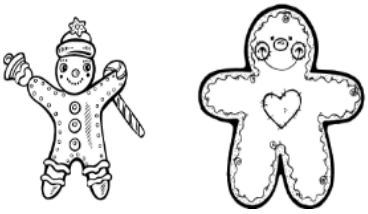

Circle the thinner gingerbreadman.

15)

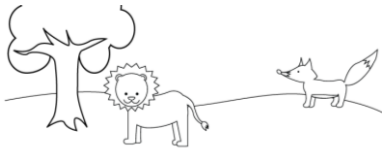

The lion is ……. the tree.(Near/ Far)

16)

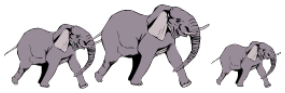

Number the following group with 1,2 and 3 to show which one is big, bigger and biggest.

☐ ☐ ☐

17)

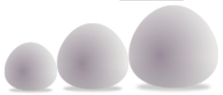

Number the following group with 1,2 and 3 to show which one is tall, taller,tallest.

☐ ☐ ☐

18)

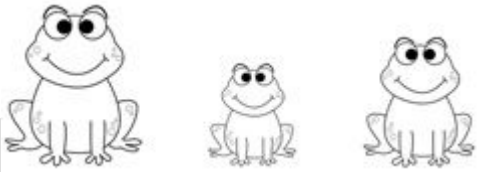

Circle the shortest animal.